Mengen bis 20 erfassen

Schwierig ● ● ●

MA.1.A.1 1. Klasse

NAME _____ DATUM _____

SO FUNKTIONIERT ES

Schau die Punkte kurz an, ohne zu zählen. Wie viele sind es? Schreibe die Zahl in das Kästchen.

1

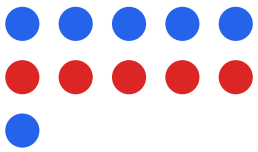

2

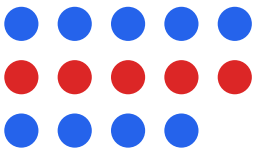

3

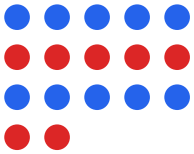

4

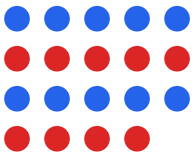

5

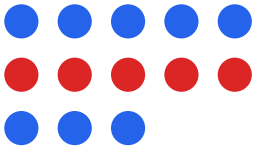

6

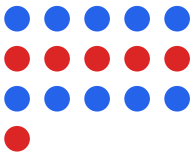

7

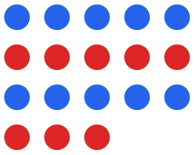

8

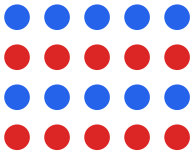

9

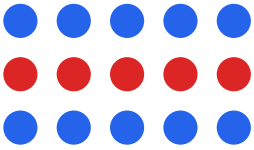

Lösungen

Mengen bis 20 erfassen

Schwierig ● ● ●

1

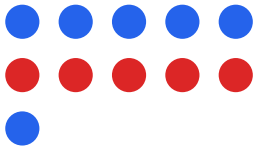

11

2

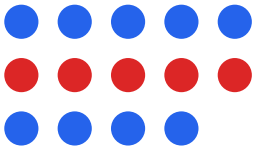

14

3

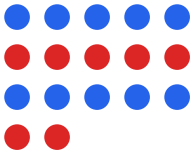

17

4

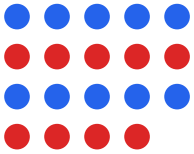

19

5

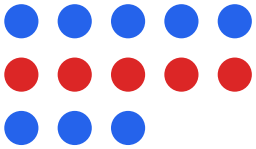

13

6

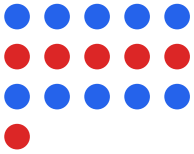

16

7

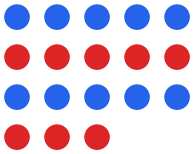

18

8

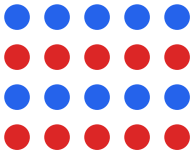

20

9

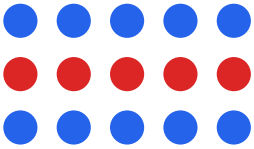

15